Kindergarten Counting Worksheet

Name_____

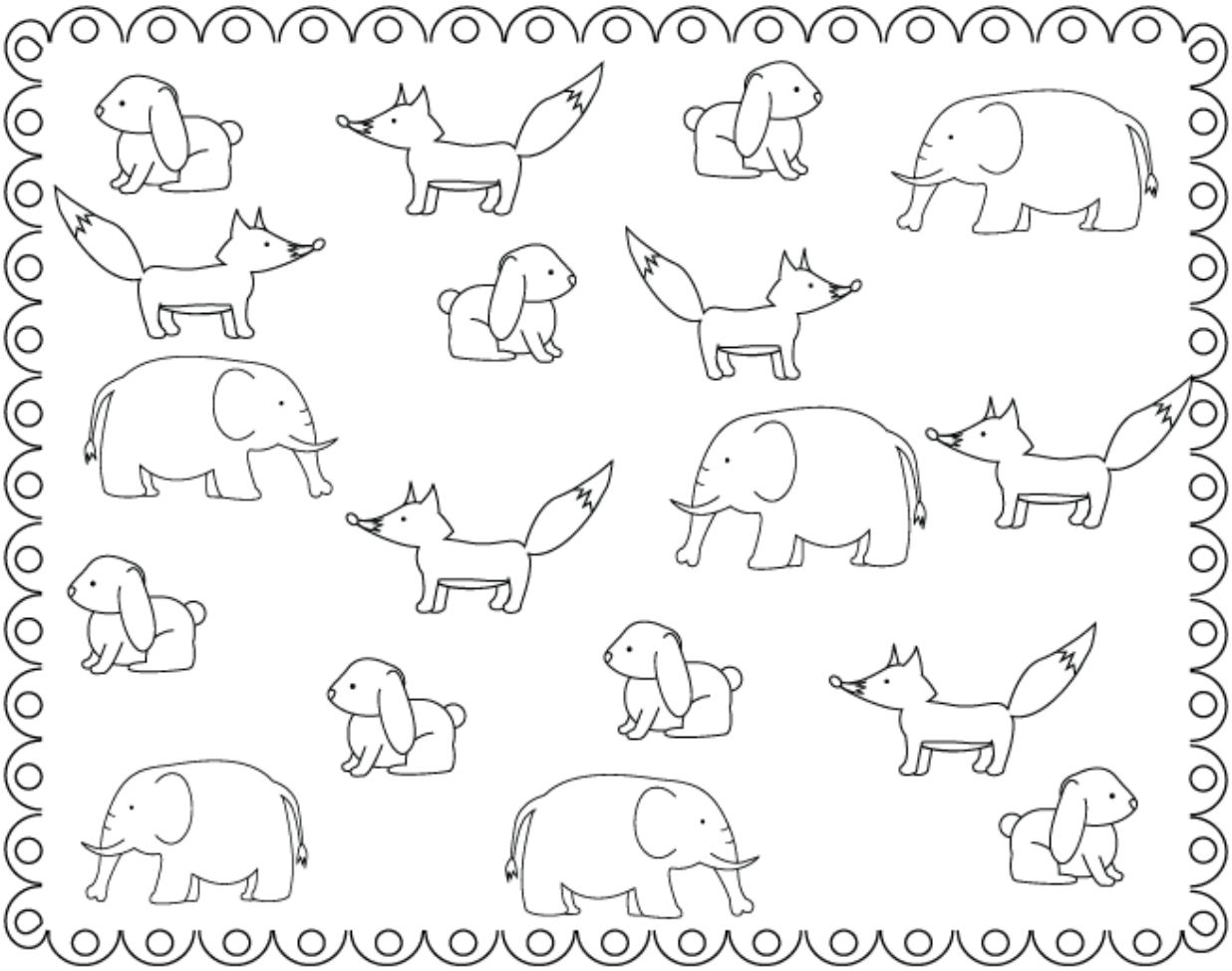

Count the number of animals. Write the total number of each animal at the bottom.

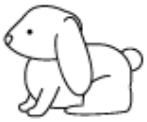 = ☐ 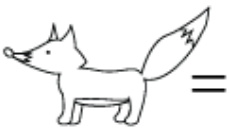 = ☐ 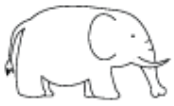 = ☐