Name: _____ **Date:** _____

1. Which graph represents a function?

A. 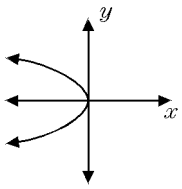

B. 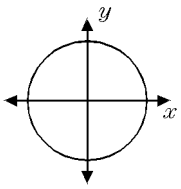

C. 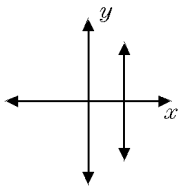

D. 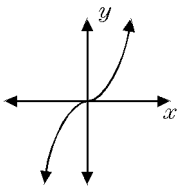

2. Which diagram is not the graph of a function?

A. 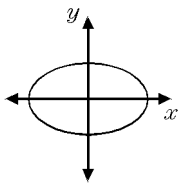

B. 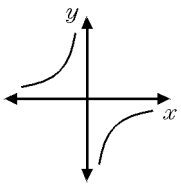

C. 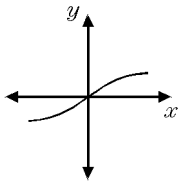

D. 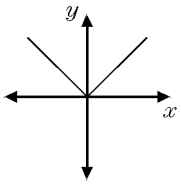

3. Which diagram shows a relation that is *not* a function?

A. 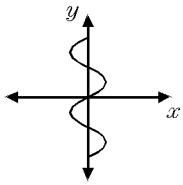

B. 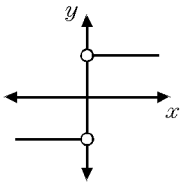

C. 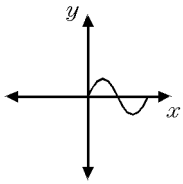

D. 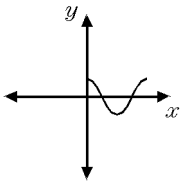

4. Which graph of a relation is also a function?

A. 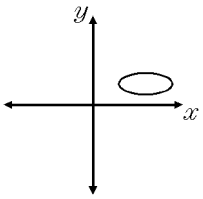

B. 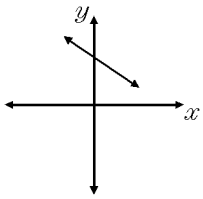

C. 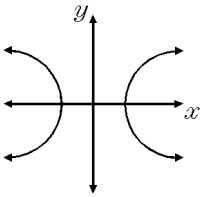

D. 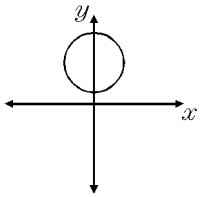

5. Which graph represents a function?

A. 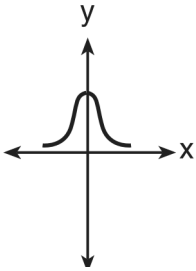

B. 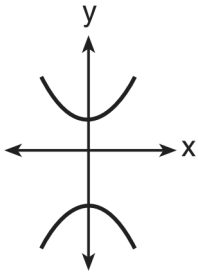

C. 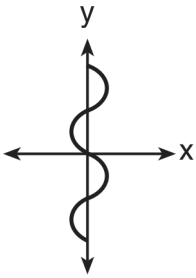

D. 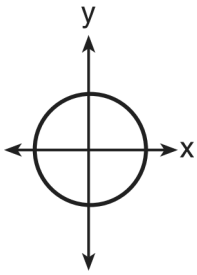