Name : _____ Score : _____

Transformation of Shapes

Sheet 2

Recognize how each shape has transformed. Write translation, reflection or rotation.

1)

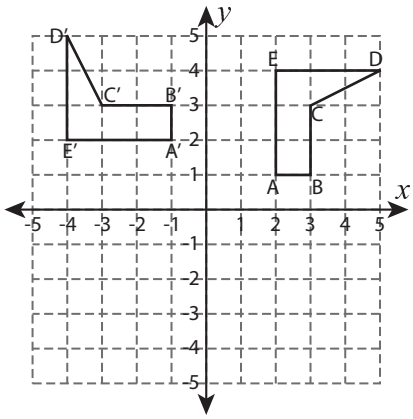

_____

2)

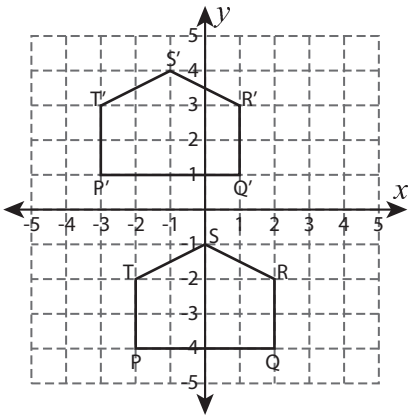

_____

3)

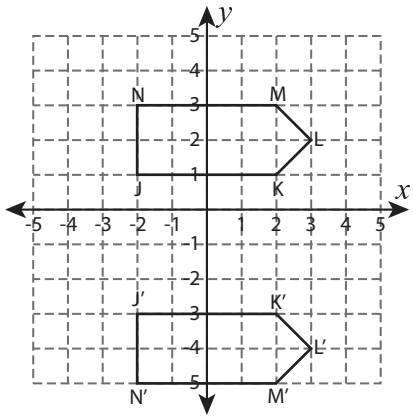

_____

4)

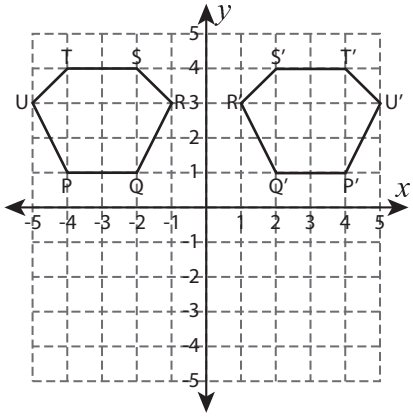

_____

5)

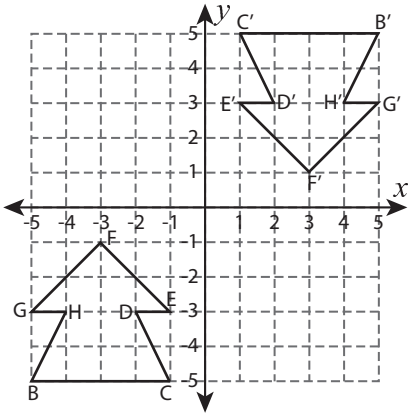

_____

6)

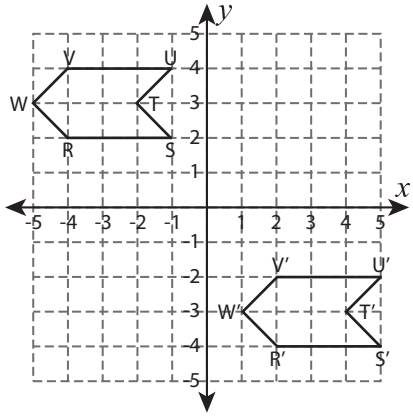

_____

7)

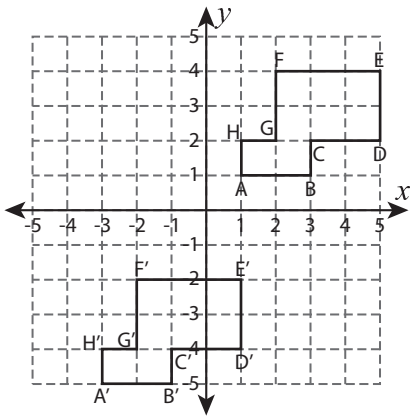

_____

8)

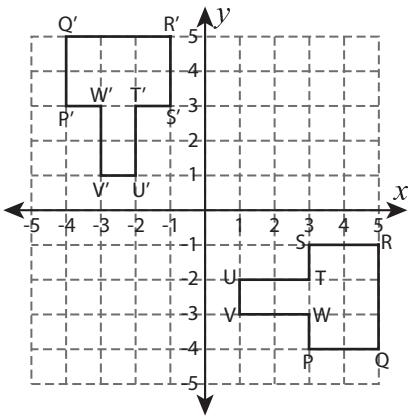

_____

9)

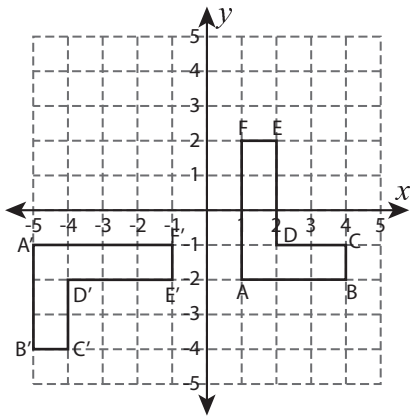

_____

Name : _____ Score : _____

Translation of Quadrilaterals

Sheet 2

Graph the image of each quadrilateral using the translation given.

1)

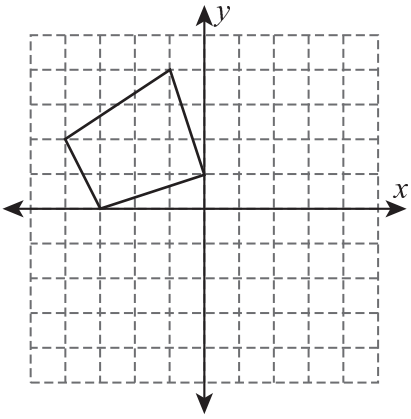

2 units right and 3 units down

2)

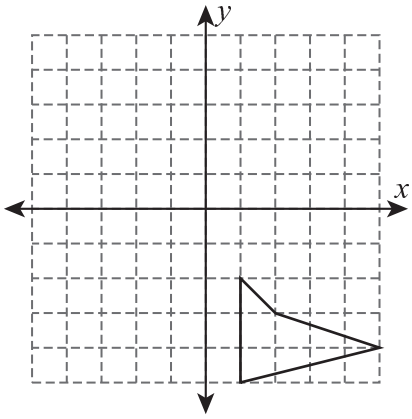

5 units left and 7 units up

3)

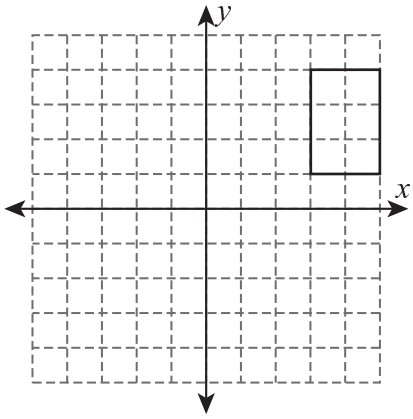

4 units down and 2 units left

4)

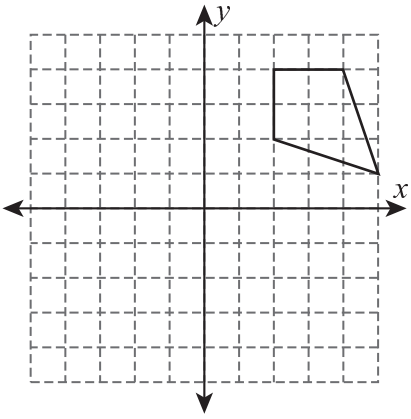

1 unit up and 7 units left

5)

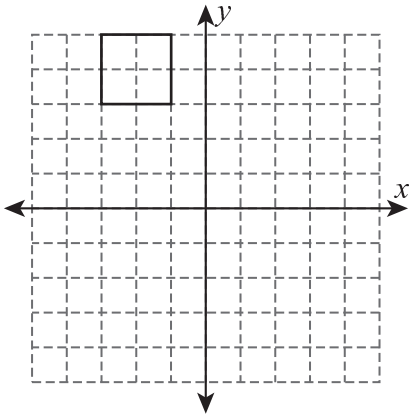

8 units down and 6 units right

6)

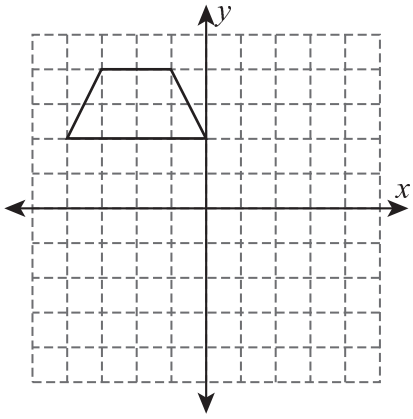

1 unit left and 5 units down

7)

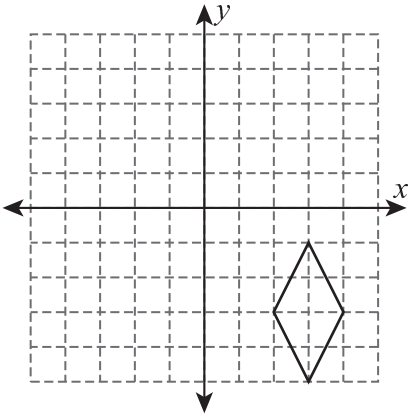

6 units left and 2 units up

8)

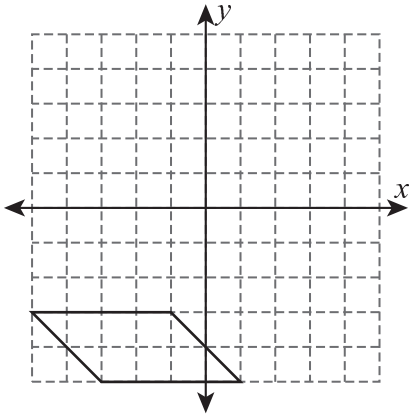

3 units right and 8 units up

9)

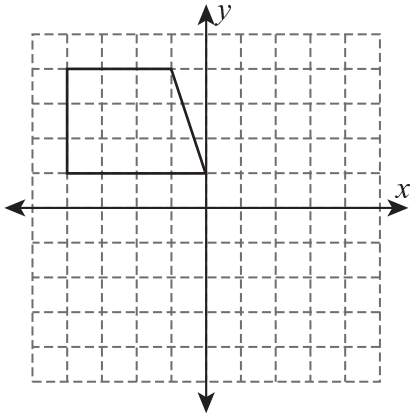

4 units right

Name : _____ Score : _____

Rotation of Shapes - Multiple Choice

Sheet 1

1) Which one of the following is a 90^0 clockwise rotation of 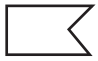 about the origin?

a) 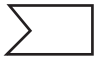 b) 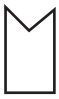 c) 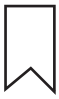

2) Which one of the following is a 90^0 counterclockwise rotation of 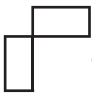 about the origin?

a) 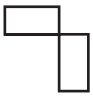 b) 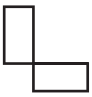 c) 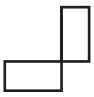

3) Which one of the following is a 180^0 rotation of 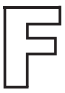 about the origin?

a) 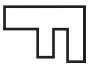 b) 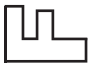 c) 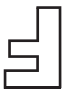

4) Which one of the following is a 90^0 counterclockwise rotation of 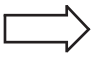 about the origin?

a) 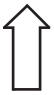 b) 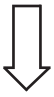 c) 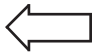

5) Which one of the following is a 180^0 rotation of 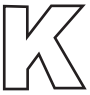 about the origin?

a) 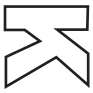 b) 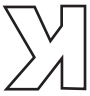 c) 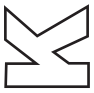

6) Which one of the following is a 90^0 clockwise rotation of 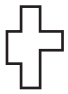 about the origin?

a) 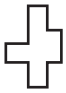 b) 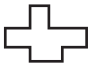 c) 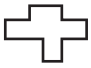

7) Which one of the following is a 90^0 counterclockwise rotation of 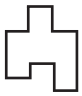 about the origin?

a) 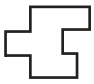 b) 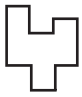 c) 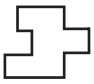

8) Which one of the following is a 90^0 clockwise rotation of 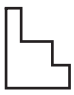 about the origin?

a) 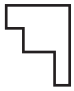 b) 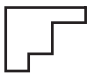 c) 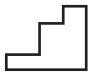

Name : _____ Score : _____

Reflect the Shapes

Sheet 3

Graph the image of each shape after the given reflection.

1)

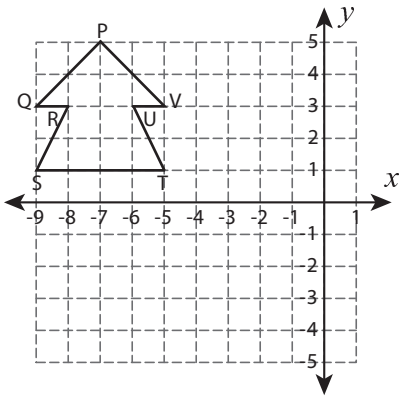

Reflection across the line x = –4

2)

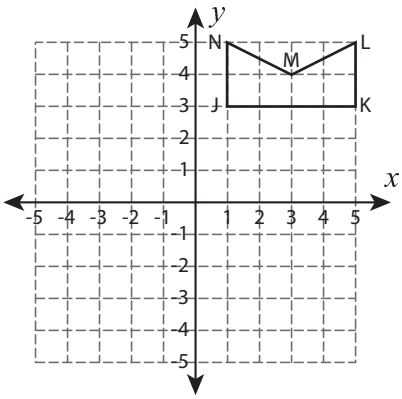

Reflection across the line y = 1

3)

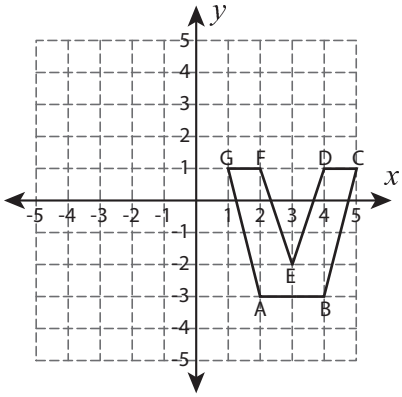

Reflection across the y-axis

4)

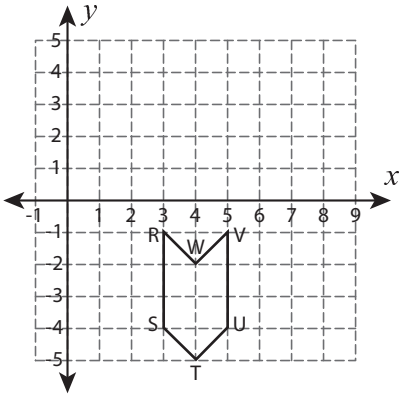

Reflection across the line x = 6

5)

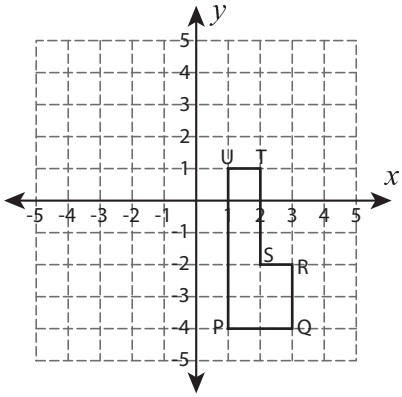

Reflection across the line x = –1

6)

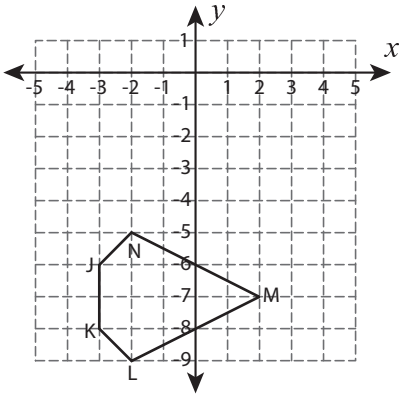

Reflection across the line y = –5

7)

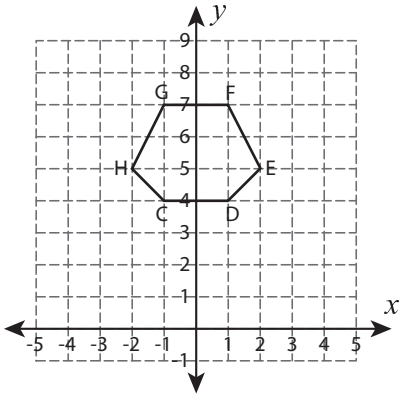

Reflection across the line y = 3

8)

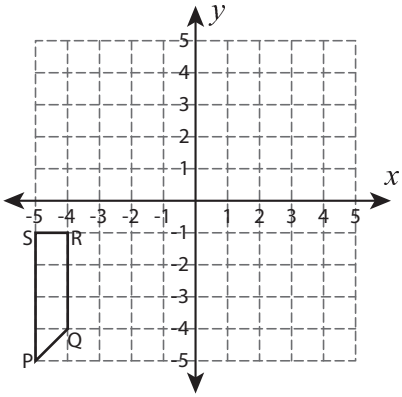

Reflection across the line x = –2

Name : _____ Score : _____

Transform the Shapes

Sheet 1

Graph the image of each shape after the given transformation.

1)

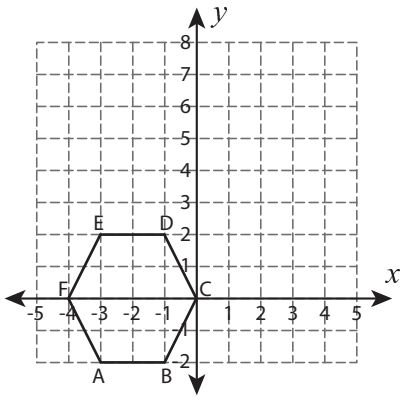

Reflection across the line y = 3

2)

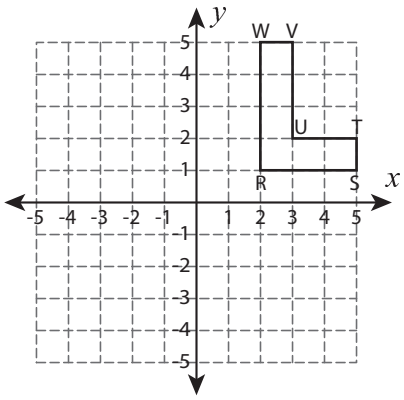

90^0 counterclockwise rotation about the origin

3)

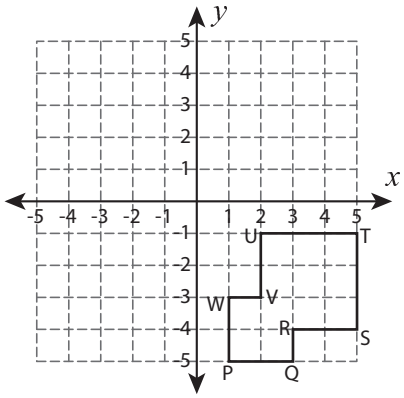

Translate 6 units up and 4 units left

4)

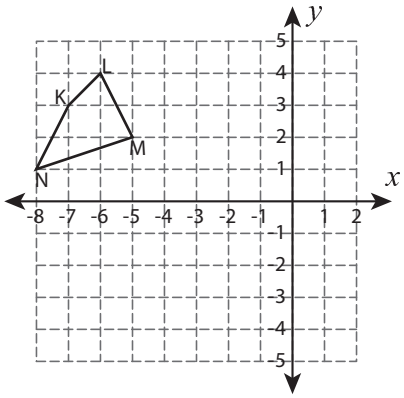

Reflection across the line x = –4

5)

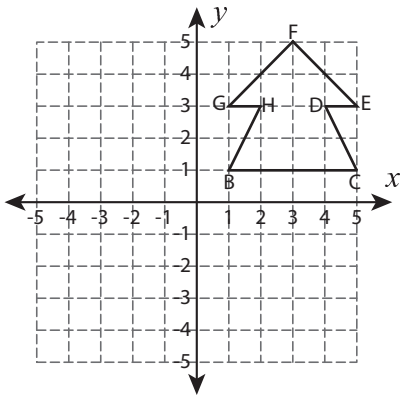

180^0 rotation about the origin

6)

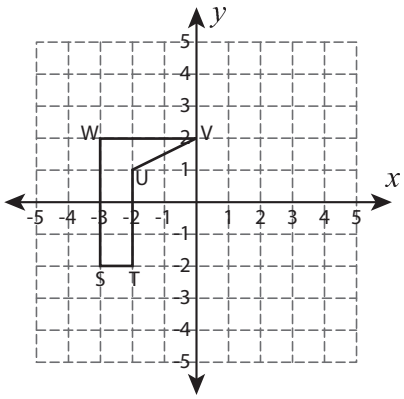

Translate 5 units right and 3 units down

7)

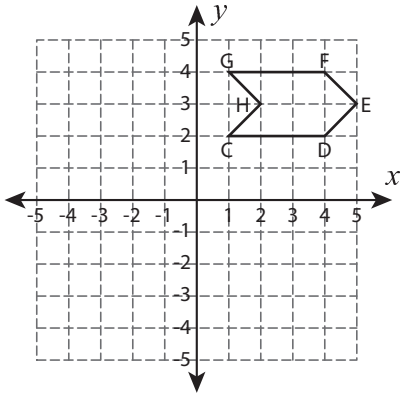

Reflection across the x-axis

8)

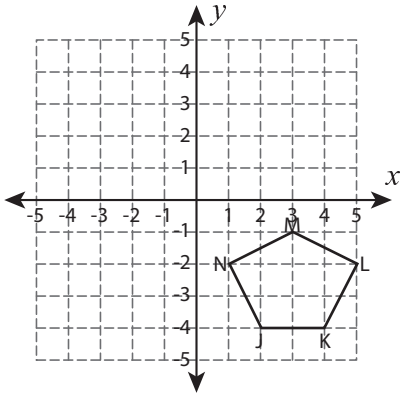

90^0 clockwise rotation about the origin